Name _____

Counting Candy

Count the candy in each group and circle the number that shows how many.

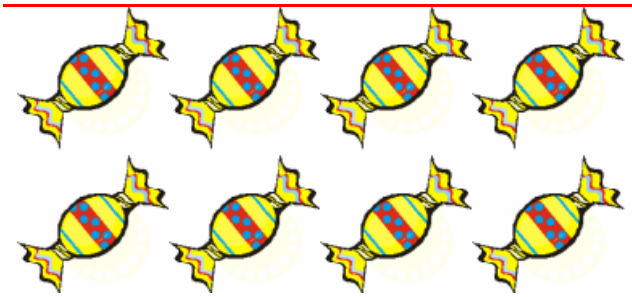

5 6 7 8 9 10

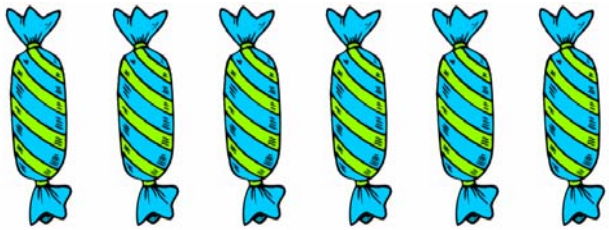

5 6 7 8 9 10

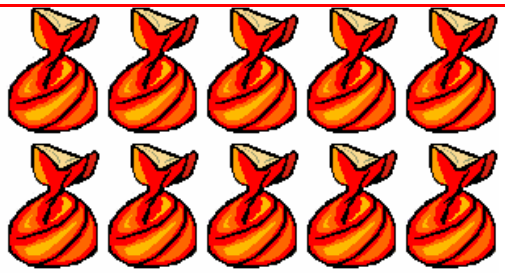

5 6 7 8 9 10

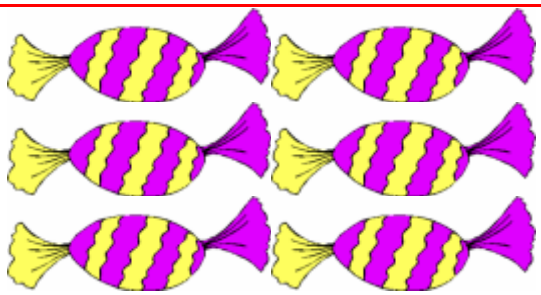

5 6 7 8 9 10

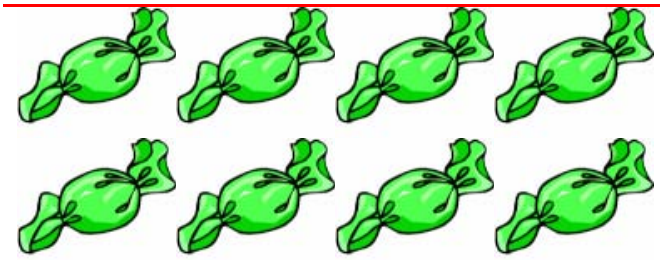

5 6 7 8 9 10

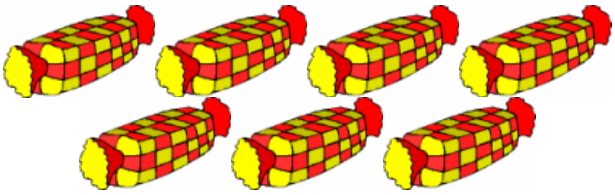

5 6 7 8 9 10

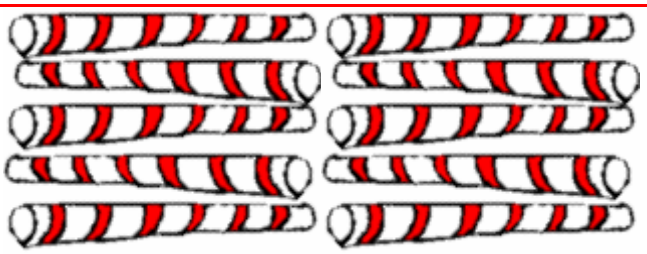

5 6 7 8 9 10

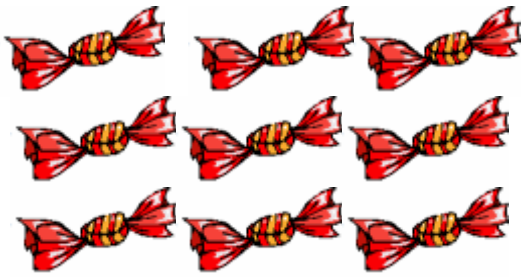

5 6 7 8 9 10

Copyright ©2007 T. Smith Publishing. All rights reserved.

Images © 2007 JupiterImages Corporation

Counting Candy

Count the candy in each group and circle the number that shows how many.

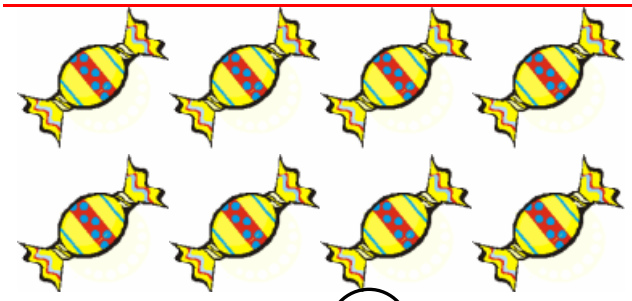

5 6 7 8 9 10

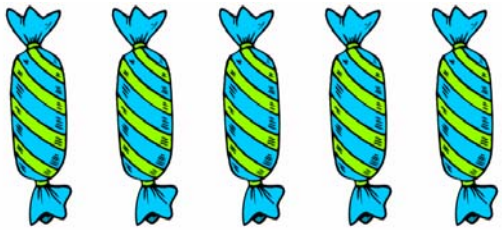

5 6 7 8 9 10

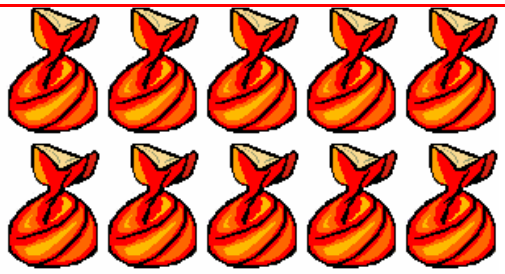

5 6 7 8 9 10

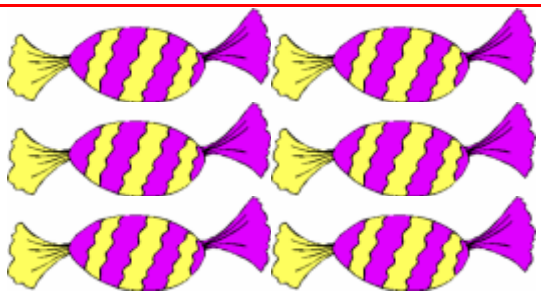

5 6 7 8 9 10

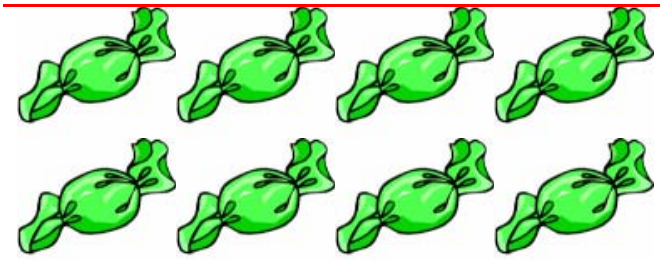

5 6 7 8 9 10

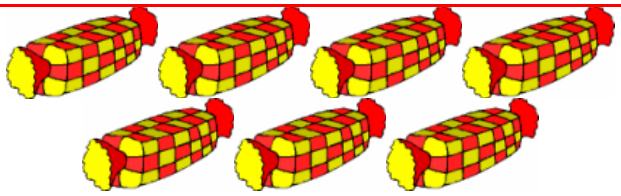

5 6 7 8 9 10

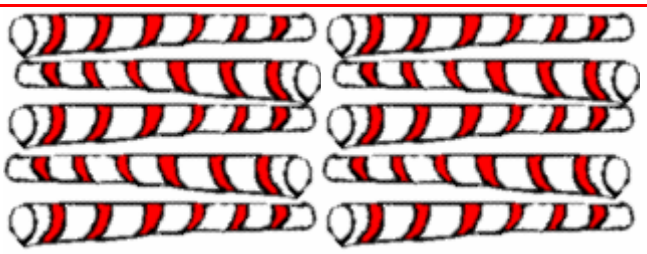

5 6 7 8 9 10

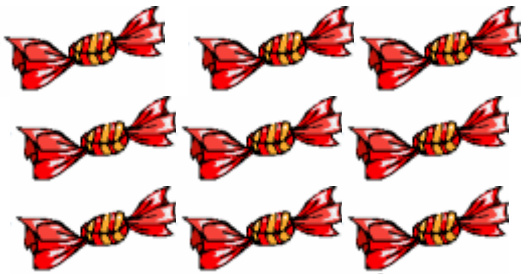

5 6 7 8 9 10

Copyright ©2007 T. Smith Publishing. All rights reserved.

Images © 2007 JupiterImages Corporation