Name _____

Counting Fun

Count the shapes and write the number on the line.

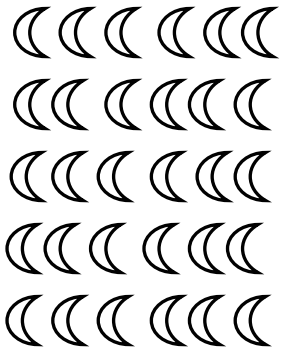

_____

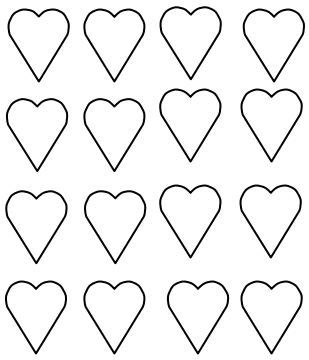

_____

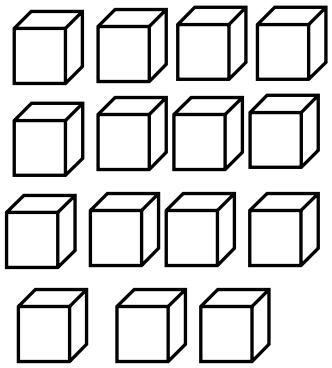

_____

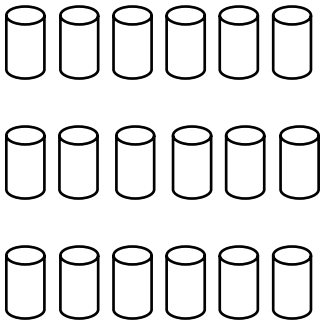

_____

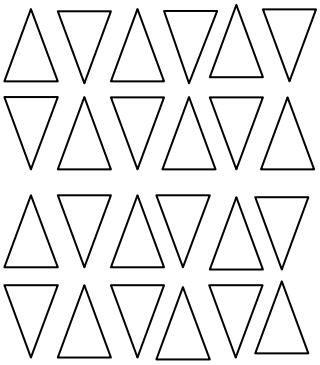

_____

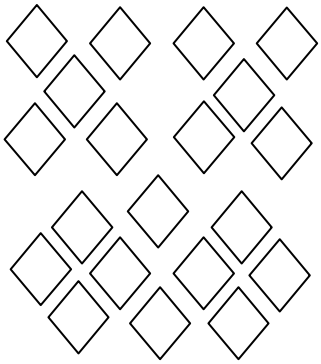

_____

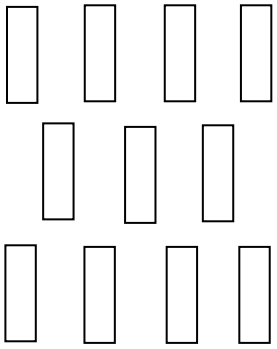

_____

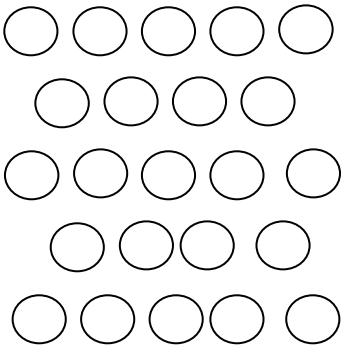

_____

Copyright © 2006. T. Smith Publishing. All rights reserved.

Answer key

Counting Fun

Count the shapes and write the number on the line.

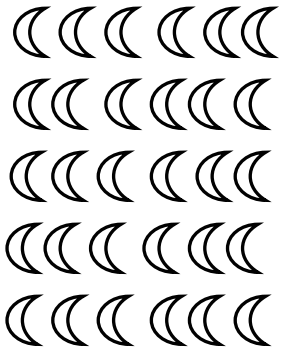

30

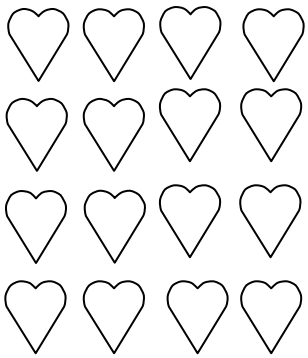

16

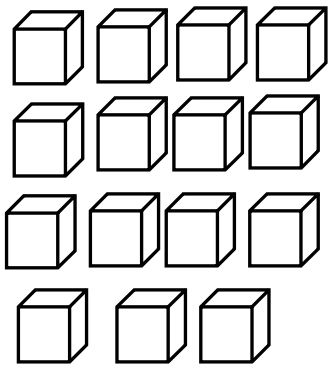

15

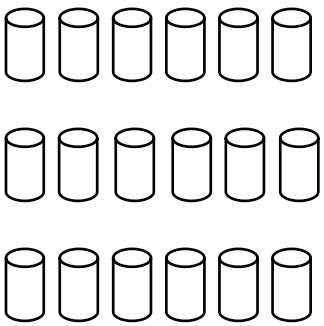

18

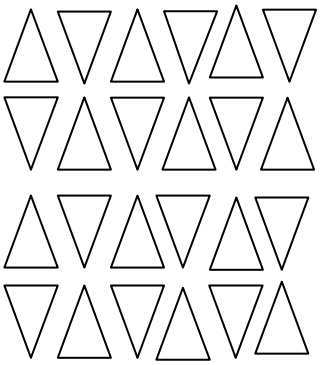

24

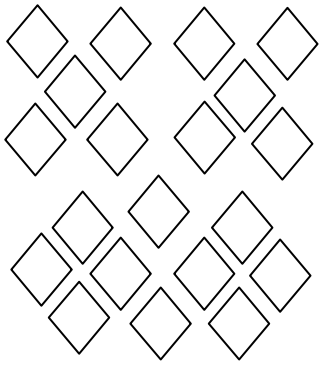

20

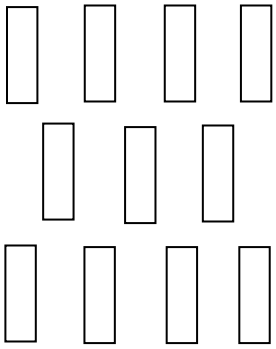

11

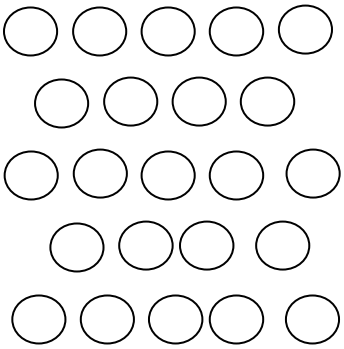

23

Copyright © 2006. T. Smith Publishing. All rights reserved.