Name _____

Counting Shapes

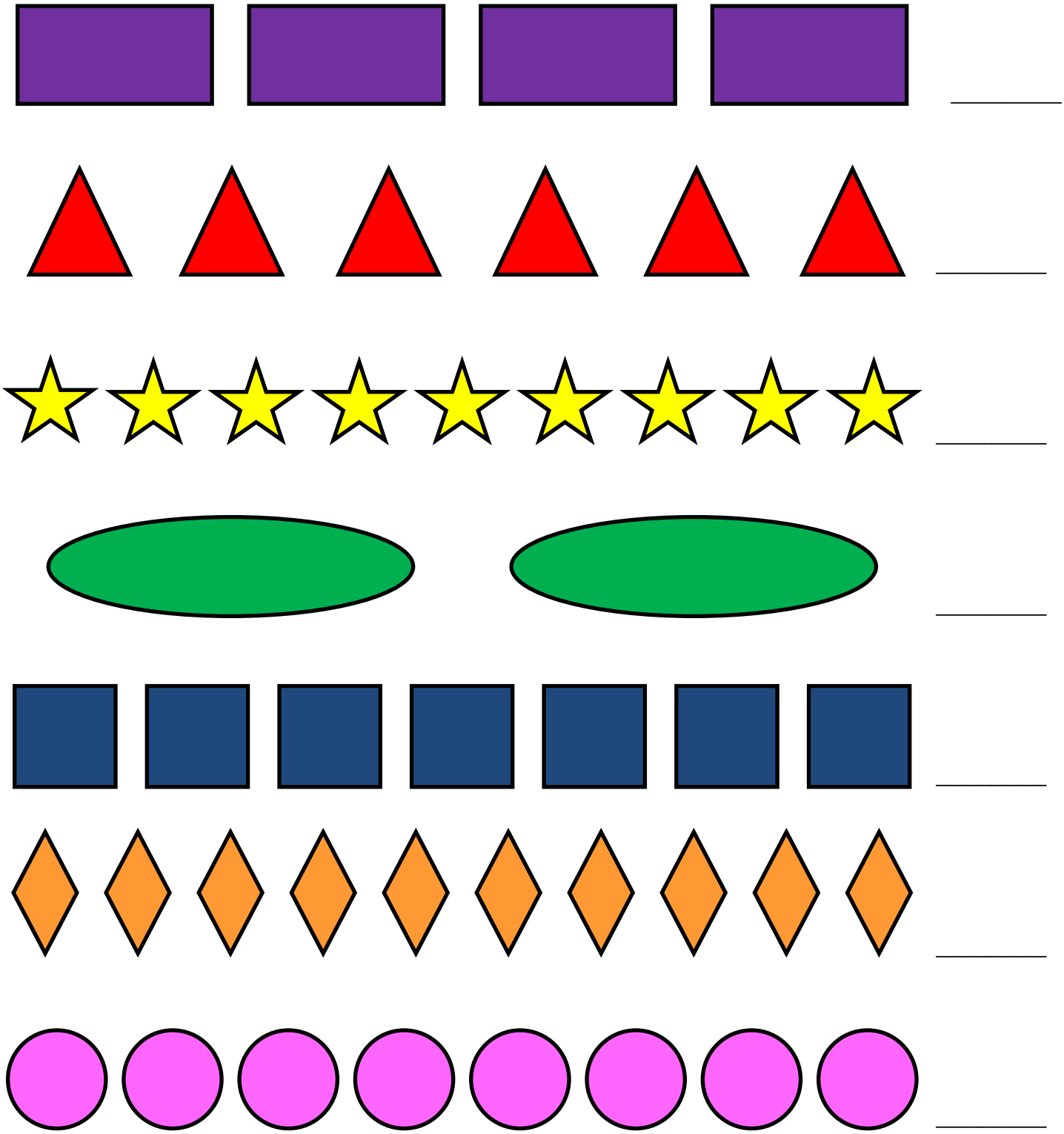

Count the number of shapes. Then write the number on the line.

©2009 Worksheet Universe. All rights reserved.

Counting Shapes

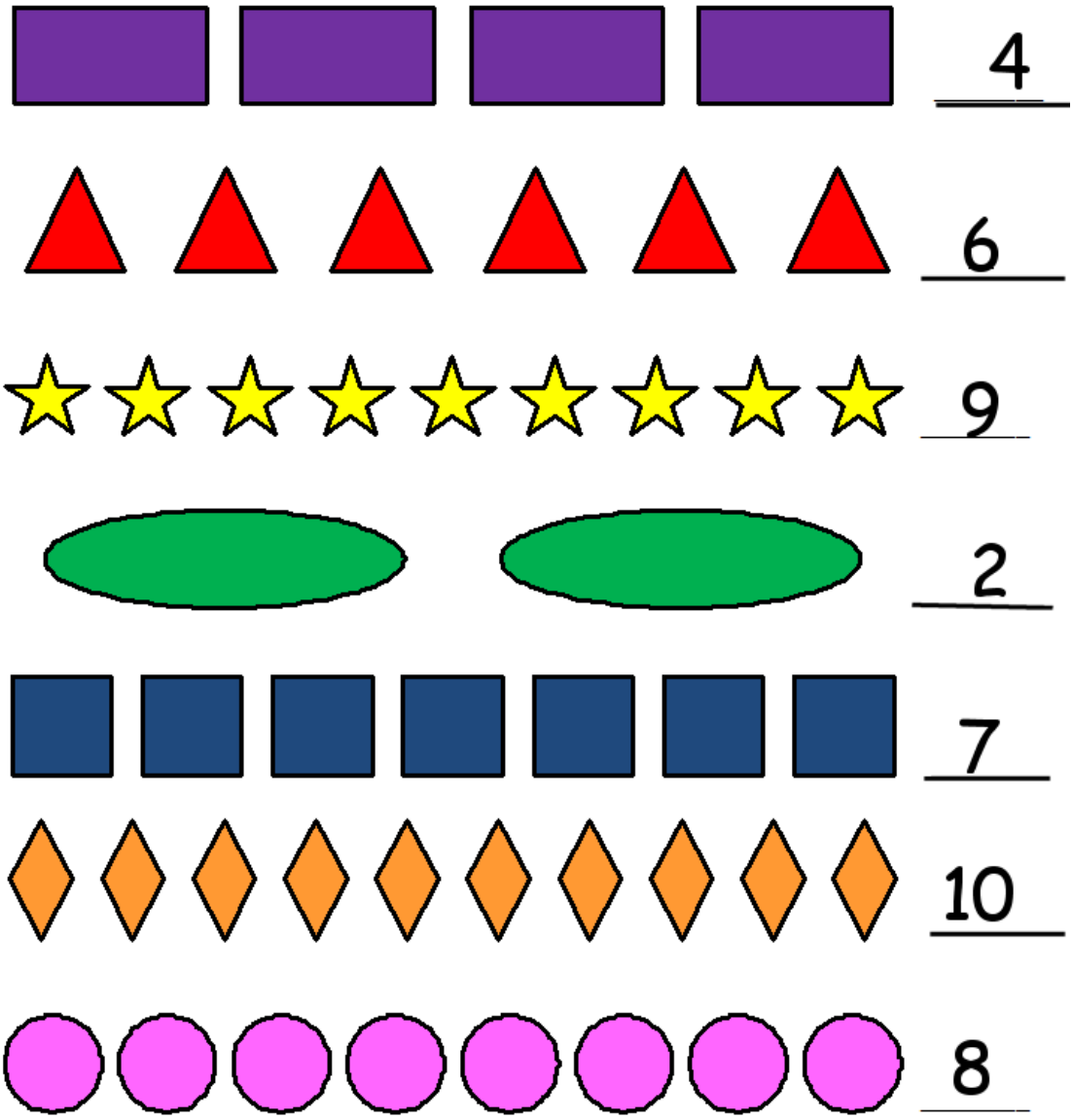

Count the number of shapes. Then write the number on the line.

©2009 Worksheet Universe. All rights reserved.