Counting Worksheet 2
Counting items from 11-20

Name _____

Counting

Worksheet 2

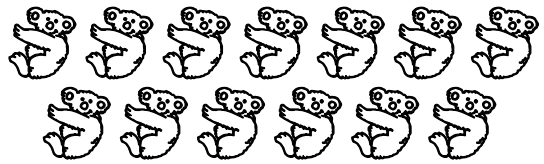

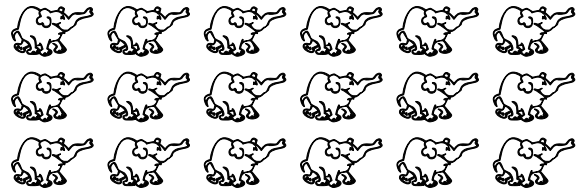

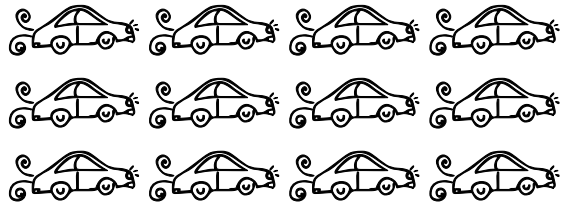

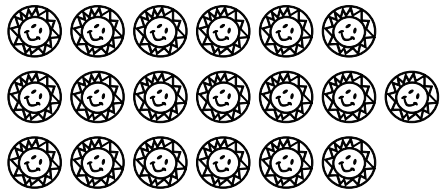

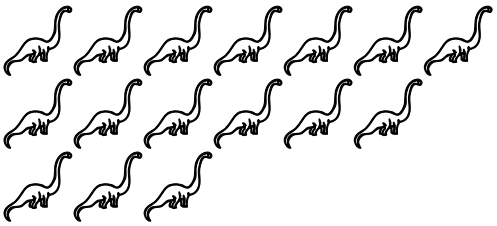

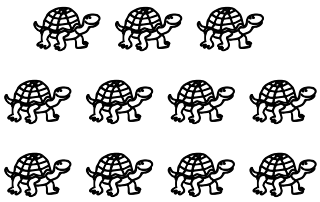

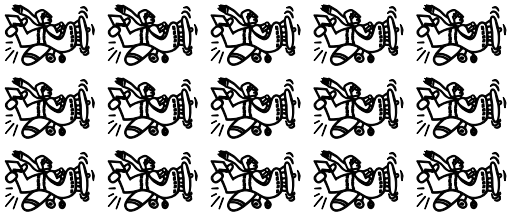

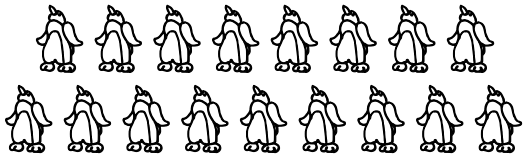

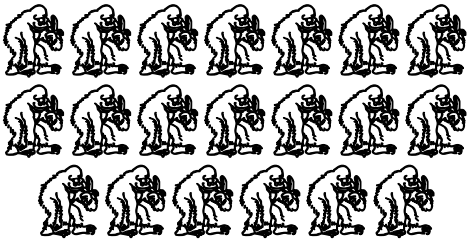

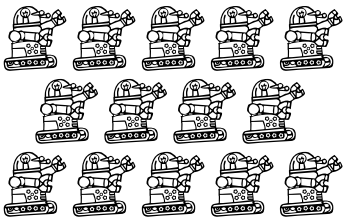

Draw a line from each group of objects to the number that tells how many.

11

12

13

14

15

16

17

18

19

20

Copyright © 2011 Worksheet Universe. All rights reserved.

Counting Worksheet 2
Counting items from 11-20

Name _____

Counting
Worksheet 2

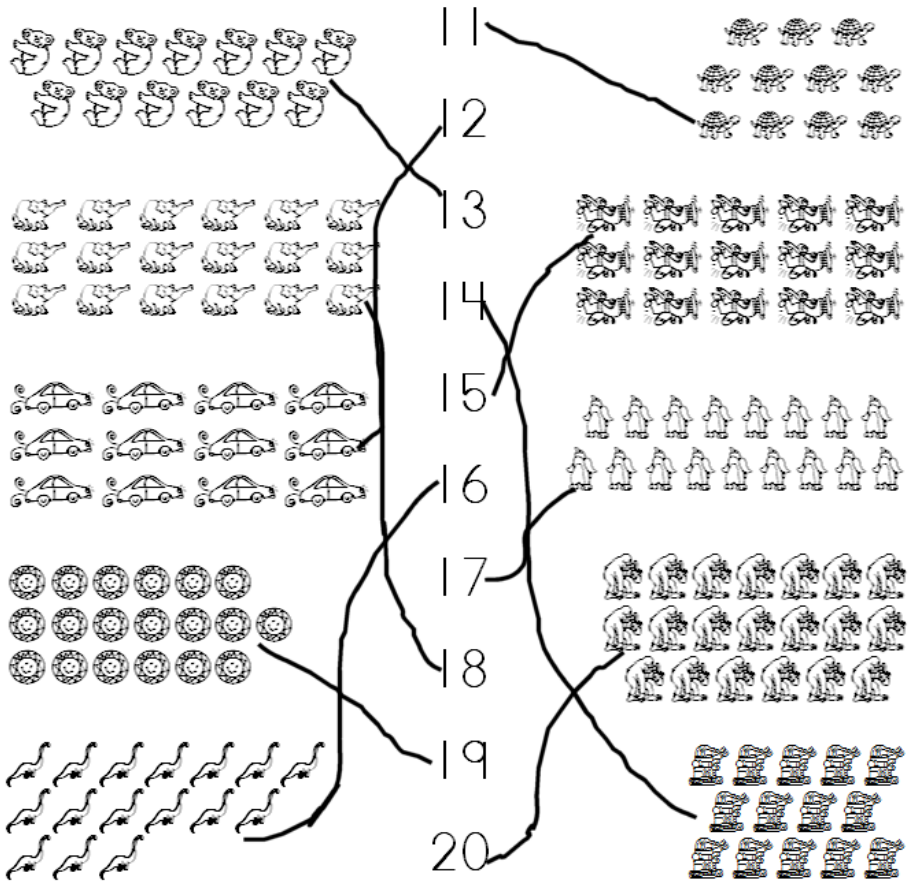

Draw a line from each group of objects to the number that tells how many.

www.worksheetuniverse.com

Copyright © 2011 Worksheet Universe. All rights reserved.