Name _____

More or Less

Circle the row that has fewer dots. Write the total number of dots in the box.

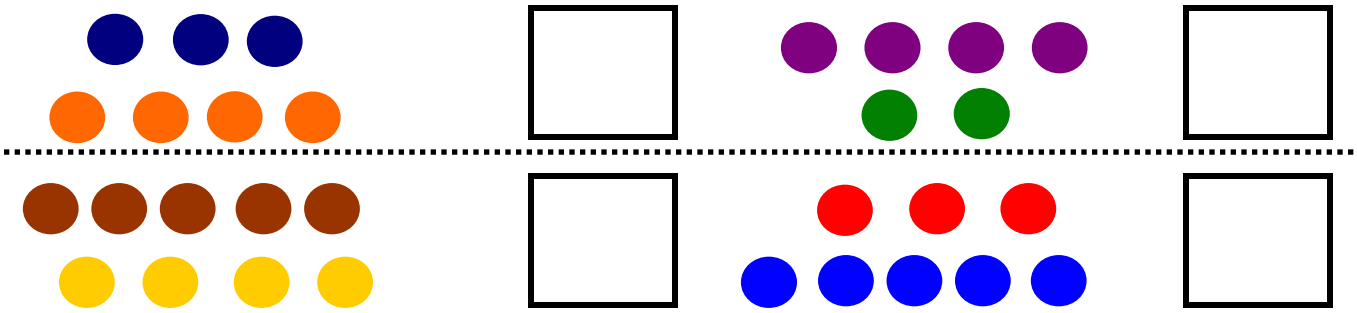

Circle the row that has more dots. Write the total number of dots in the box.

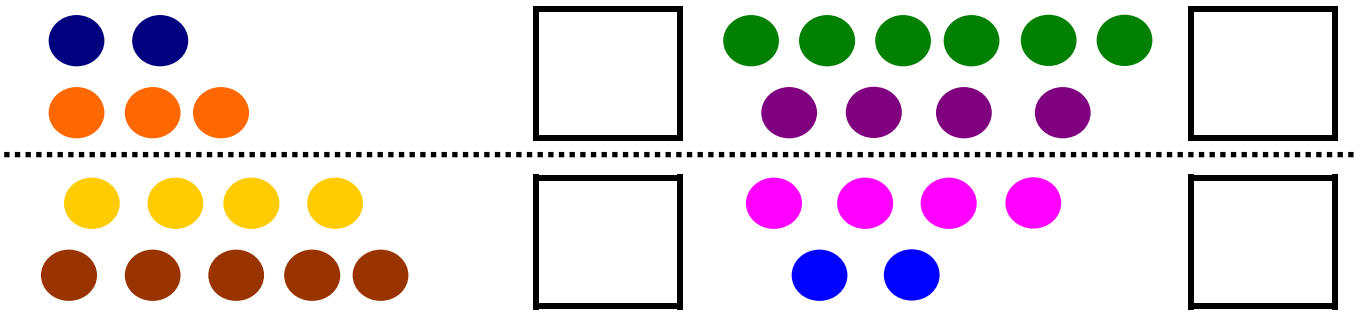

Circle the set that has fewer dots. Write the total number of dots in the box.

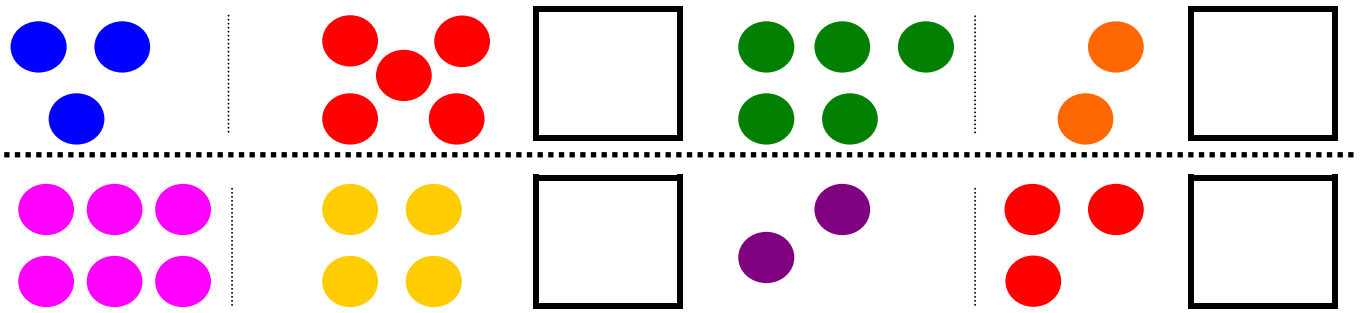

Circle the set that has more dots. Write the total number of dots in the box.

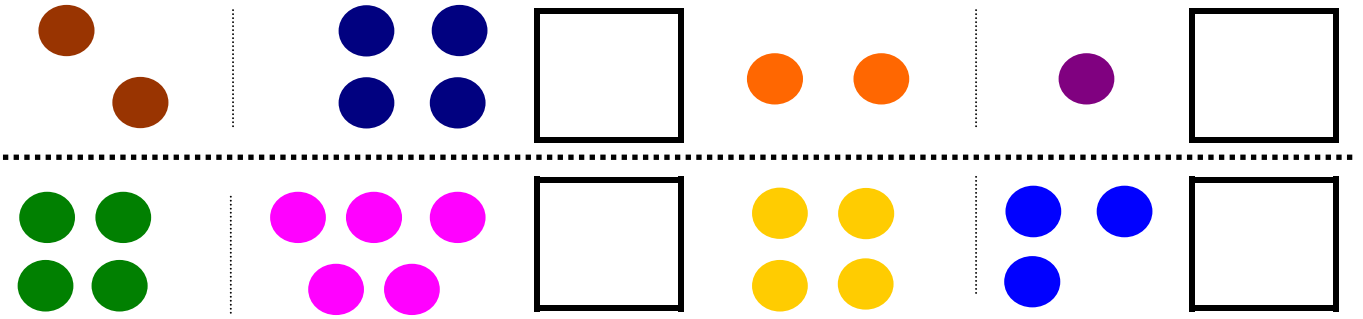

Copyright © 2006 T. Smith Publishing. All rights reserved.

More or Less

Circle the row that has fewer dots. Write the total number of dots in the box.

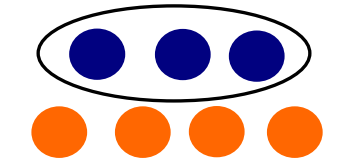

7

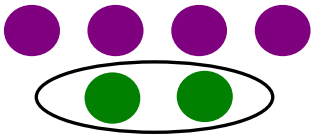

6

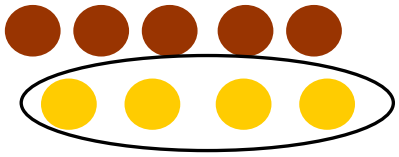

9

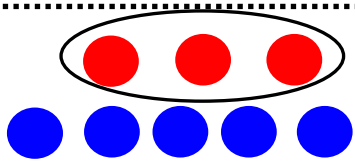

8

Circle the row that has more dots. Write the total number of dots in the box.

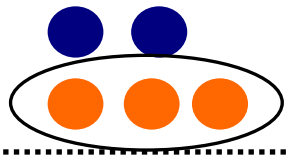

5

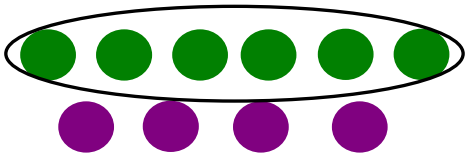

10

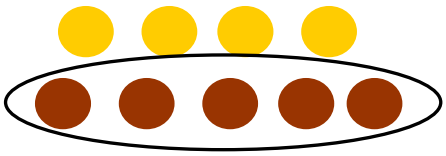

9

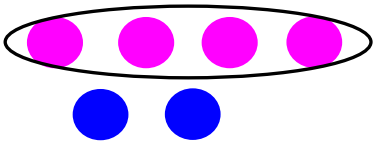

6

Circle the set that has fewer dots. Write the total number of dots in the box.

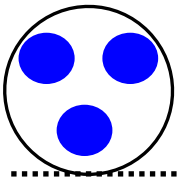

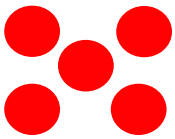

8

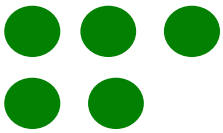

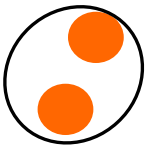

7

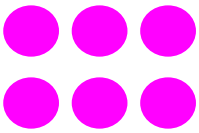

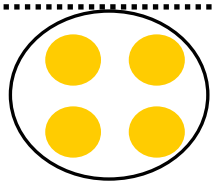

10

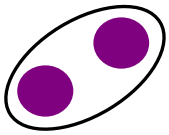

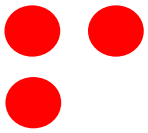

5

Circle the set that has more dots. Write the total number of dots in the box.

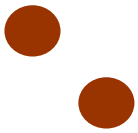

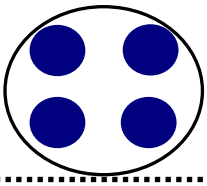

6

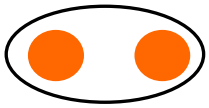

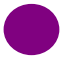

3

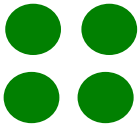

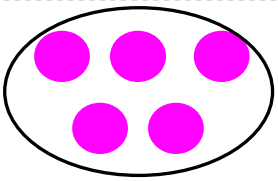

9

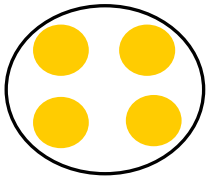

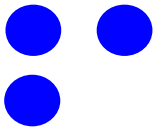

7

Copyright © 2006 T. Smith Publishing. All rights reserved.