



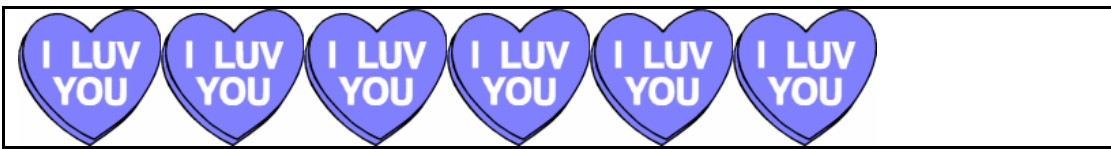





Valentine's Count

Count the items and write the number in the box.



Valentine's Count

Count the items and write the number in the box.



10




3




6




2




4



8



7



5



9